Comparing Quadrilaterals

I know the name and properties of different types of quadrilaterals.

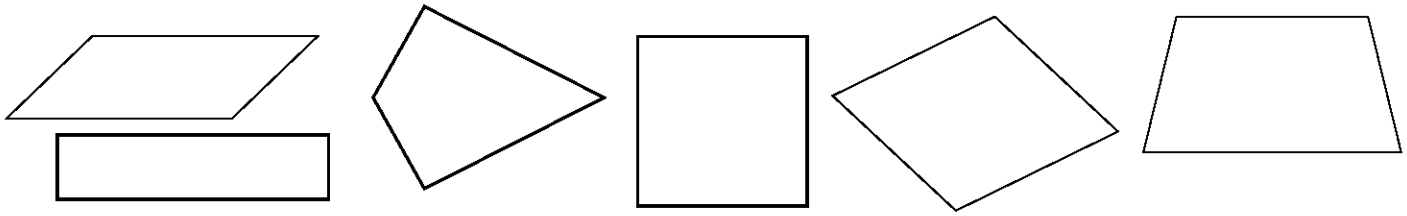

Sort the quadrilaterals into the correct box. Then name and write a mathematical fact for each quadrilateral.

	Line of Symmetry	No Line of Symmetry
A Right Angle		
No Right Angle		

Quadrilaterals

Word Bank

square	rectangle	parallelogram	rhombus	trapezium	kite
parallel	equal	acute	obtuse	line of symmetry	

Comparing Quadrilaterals

Answers

Sort the quadrilaterals into the correct box. Then name and write a mathematical fact for each quadrilateral.

	Line of Symmetry	No Line of Symmetry
A Right Angle	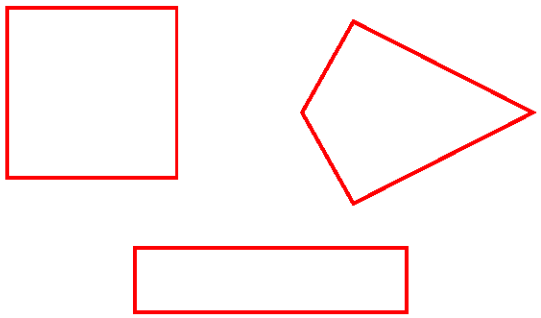	
No Right Angle	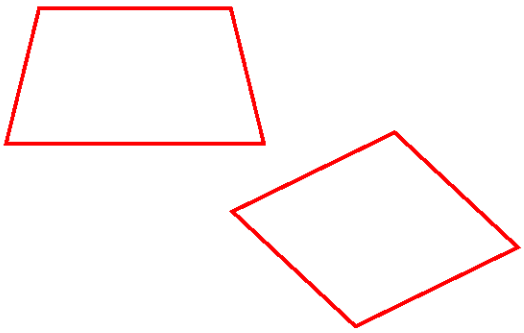	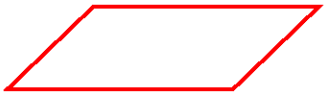

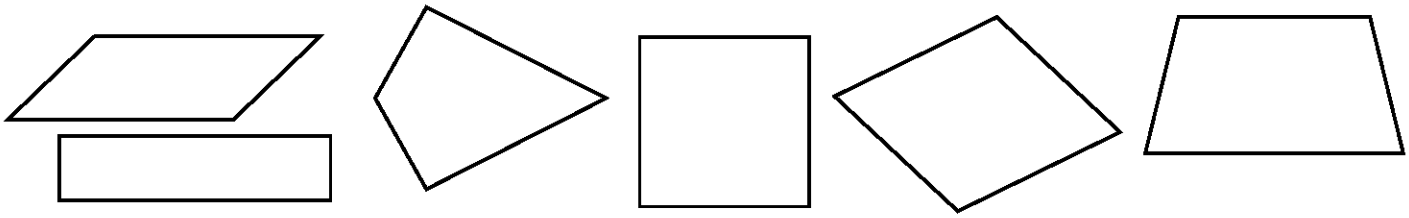

Quadrilaterals

Word Bank

square	rectangle	parallelogram	rhombus	trapezium	kite
parallel	equal	acute	obtuse	line of symmetry	