Hard

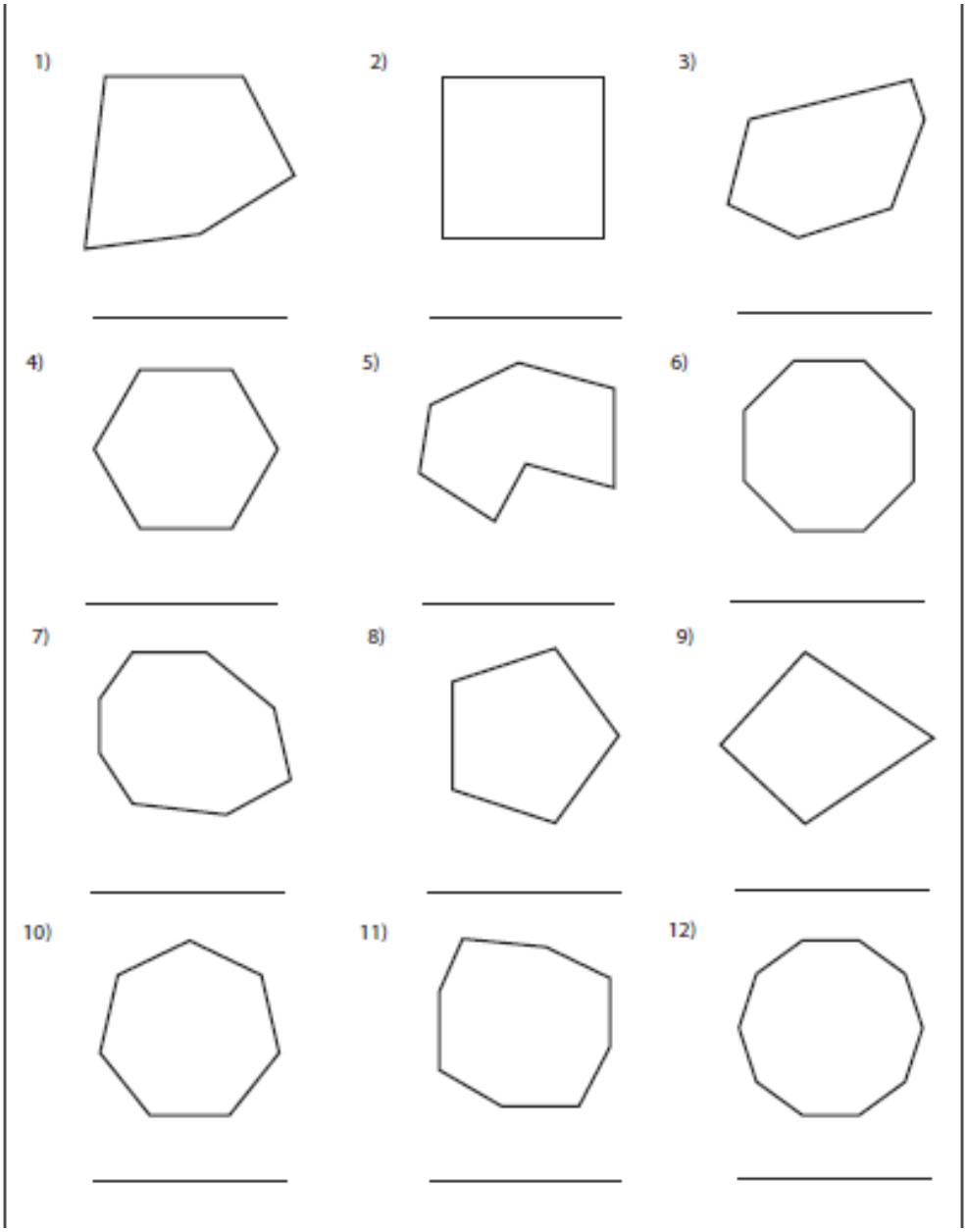

Can you name the following shapes are they regular or irregular polygons?

Harder

Can you name these shapes using their names?

For example

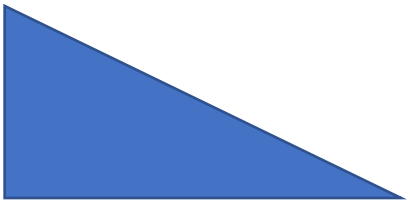

Irregular Triangle

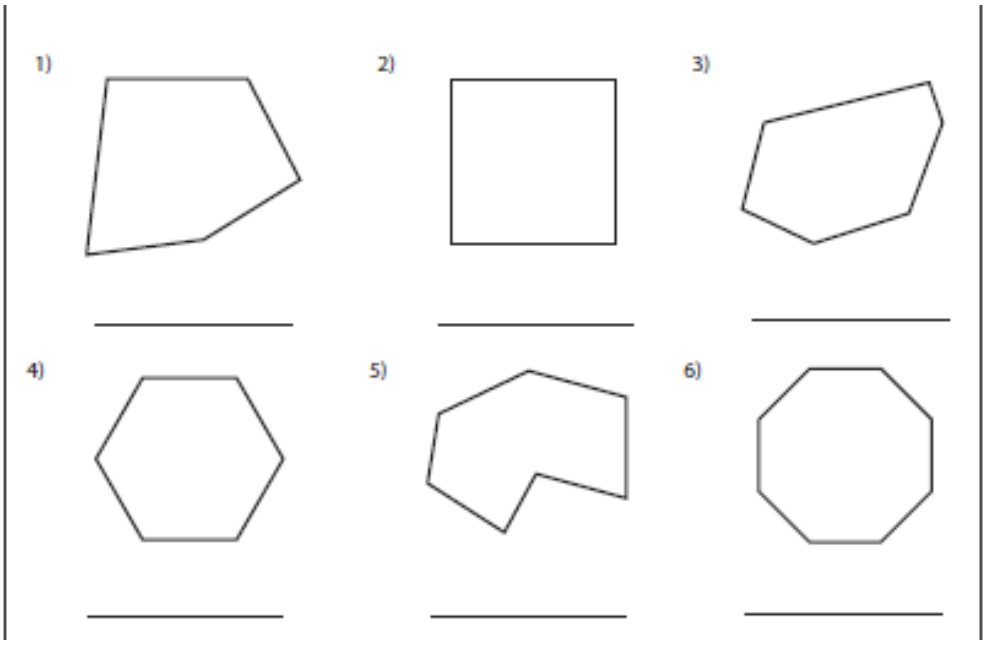

Hardest

Can you name these shapes and explain why they are regular or irregular? (TIP- mention the measurements of the sides and the angles).

1.

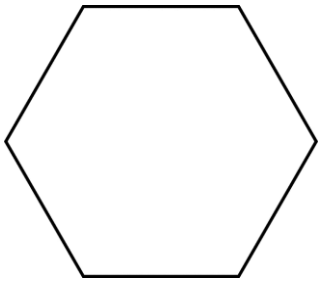

2.

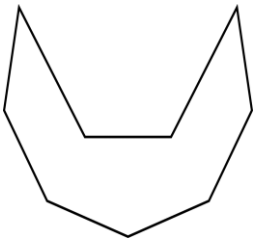

3.

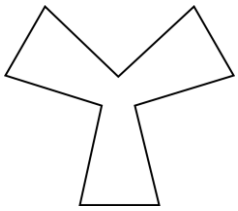

Herculean

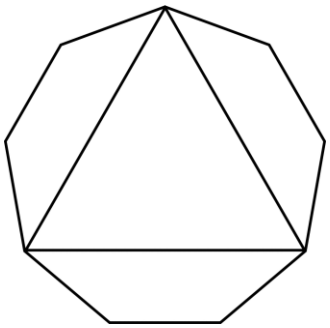

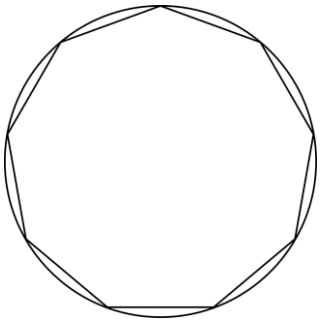

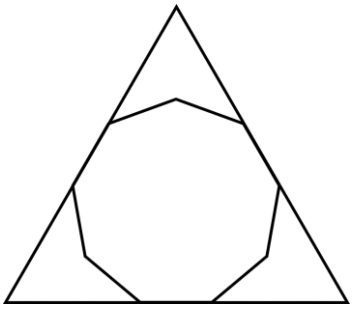

Can you name these shapes within a shape and explain why they are regular or irregular? (TIP- mention the measurements of the sides and the angles. Also, remember the polygon rule).